Name Answer Key Section _____

CHECK YOUR UNDERSTANDING QUESTIONS

Match each picture to its equation.

a)

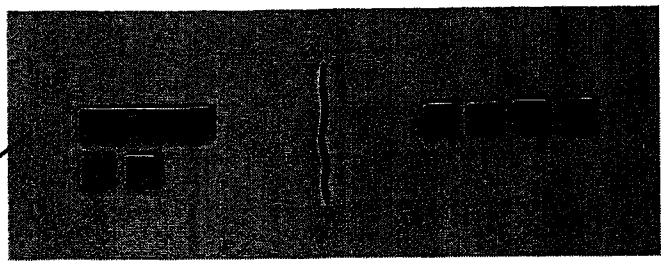

$x + 1 = 3$

b)

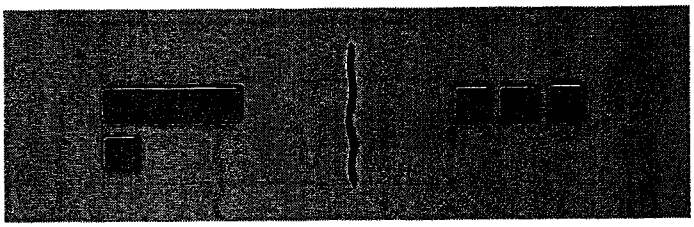

$x + 2 = 4$

c)

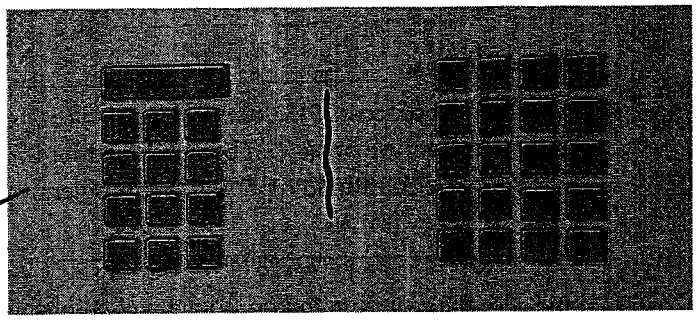

$x + 20 = 12$

d)

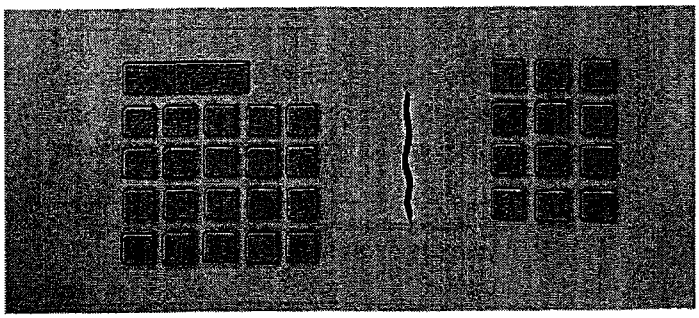

$x + 12 = 20$